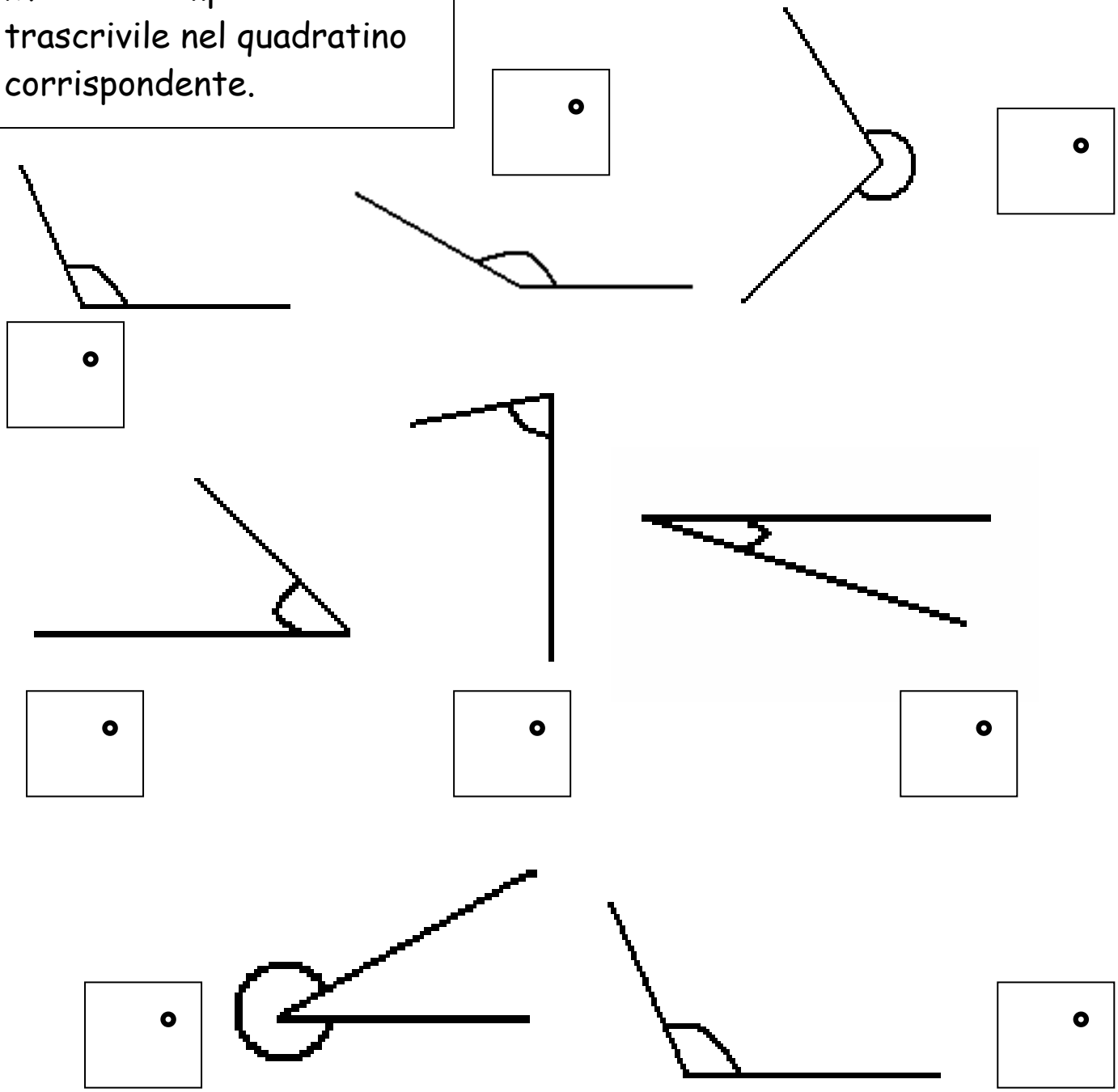

Misura le ampiezze e trascrivile nel quadratino corrispondente.

Ora disegna tu le ampiezze indicate dai due quadratini aiutandoti con il goniometro.

155°

60°

0 _____ 0 _____